ECEU574 Wireless Communication Circuits — Spring, 04
Assignment 3 — Prof. Brady

1.

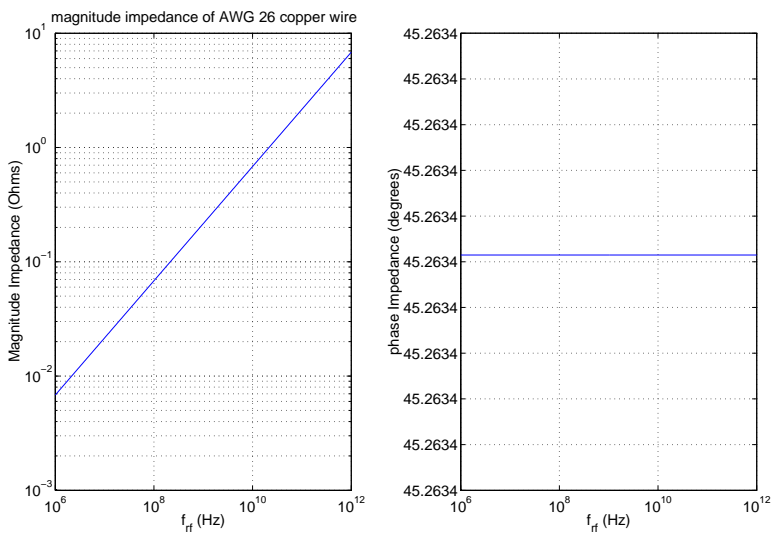

Figure 1: Impedance plots of AWG 26 copper wire.

High frequency response of straight wire. Consider a straight segment of AWG 26 copper wire having length $2.5cm$. A sinusoidal voltage of the form $V(t) = \cos(2\pi f_{rf} t)$ is applied across the wire. An ideal current meter measures the current through the wire, and the impedance is plotted versus frequency, f_{rf}. The plots are shown below.

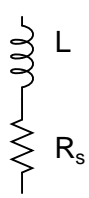

The following schematic is proposed as a model for this wire.

Figure 2: Proposed model for straight wire at high frequencies. All components are ideal, although the resistance $R_s = k_1\sqrt{f}$, where f is in Hz, and k_1 is a constant. Also, the inductance is frequency dependent, $L = k_2/\sqrt{f}$, where k_2 is a constant.

(a.) Using the plot, estimate the constants k_1 and k_2 for this model. Explain your method clearly.

2.

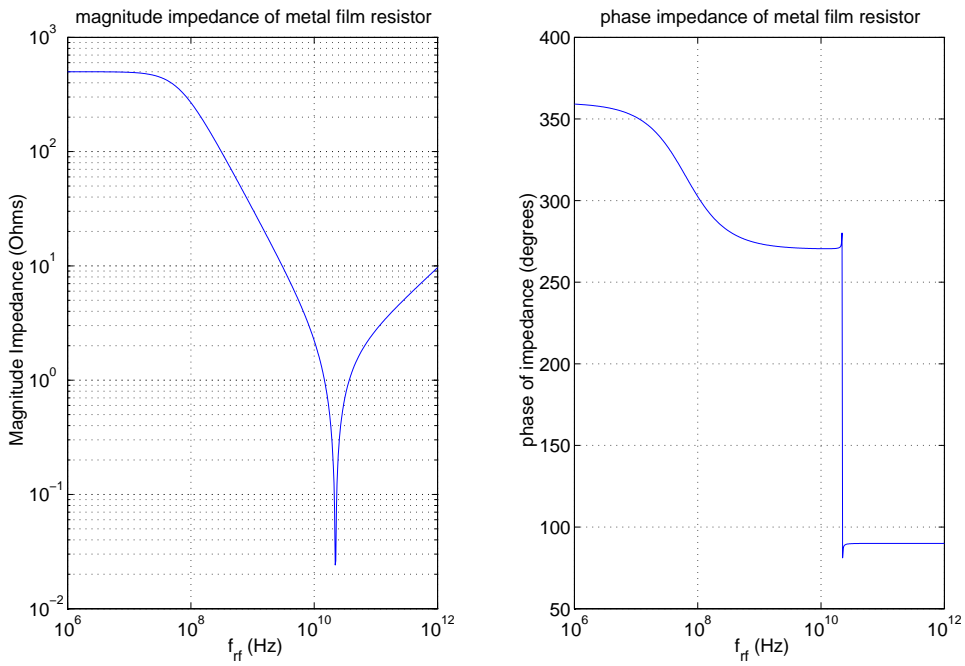

Figure 3: Impedance plots of a metal film resistor versus frequency.

(Metal Film Resistors). In this problem you will investigate and model the behavior of an metal film resistor at high frequencies.

A sinusoidal voltage of the form $V(t) = \cos(2\pi f_{rf} t)$ is applied to the terminals of a metal film resistor with nominal resistance of $R = 500\Omega$. An ideal current meter measures the current through the resistor, and the impedance is plotted versus frequency, f_{rf}. The plots are shown below. It is clear from these plots that while the resistor behaves in the expected manner for low frequencies, it is far from ideal at radio frequencies.

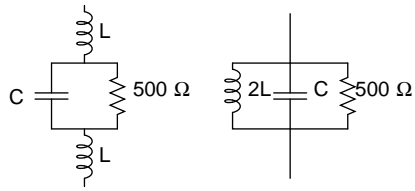

Two possible circuits are proposed to model the nonideal effects of the metal film resistor, and are shown below.

Figure 4: Proposed models for a metal film resistor at RF frequencies. All elements in these schematics are ideal, although all L's have the form $L = k_2/\sqrt{f}$, for frequency f in Hz and some unknown constant k_2.

(a.) By considering the circuit models for DC frequency, which of the two models best represents the impedance plots above, and why?
(b.) For your answer in (a.), estimate all components values from the impedance plots. Be as specific as possible, and show all work clearly.
(c.) If the leads of the resistor are each $1.25cm$ long, and are AWG 26 copper, why doesn't your model account for the lead resistance that appeared in problem 1?

3. Consider the design of a bandpass filter, with center frequency $f_c = 2.44GHz$ and a Q-factor of 24, for use in a Bluetooth chip. If the load resistance is fixed at 100Ω, find the size of the inductances L for both a series resonance and a parallel resonance circuit. Which implementation would you choose, and why?